Name_____

Count These Coins

Directions: Read each math sentence. Add the coins. Write the total value as the sum. Do your best work!

1. 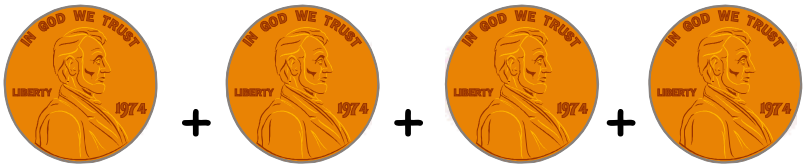

+ + + =_____¢

_____ _____ _____ _____

2. 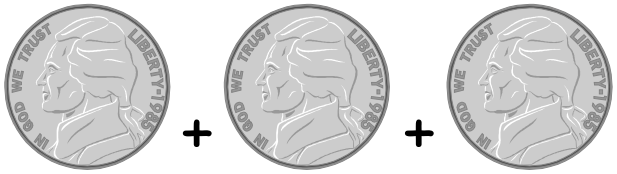

+ + =_____¢

_____ _____ _____

3. 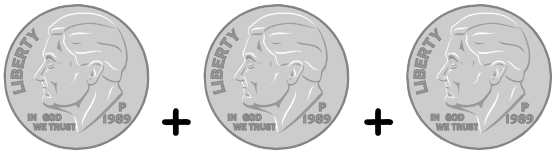

+ + =_____¢

_____ _____ _____ _____

4. 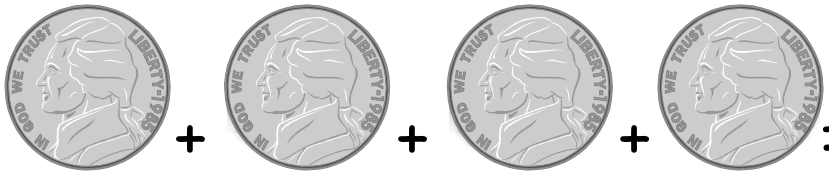

+ + + =_____¢

_____ _____ _____ _____