Name _____

Guess and Measure

Directions

For each object listed below, make a guess of how many of your feet long the object will be. Then, measure it and write the actual length in the space provided. Do not change your estimate!

Object	Estimate	Actual
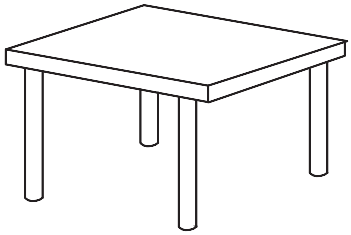	_____ my feet	_____ my feet
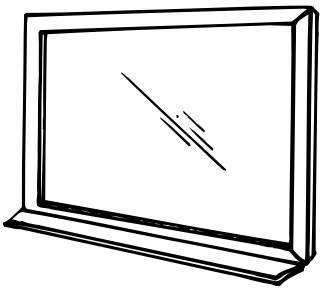	_____ my feet	_____ my feet
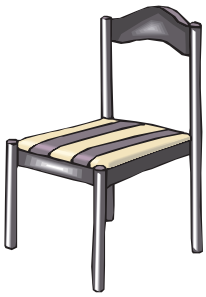	_____ my feet	_____ my feet

Name _____

Guess and Measure

Directions

For each object listed below, make a guess of how many of worms long the object will be. Then, measure it and write the actual length in the space provided. Do not change your estimate!

Object	Estimate	Actual
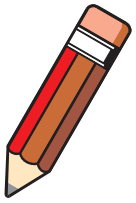	_____ worms	_____ worms
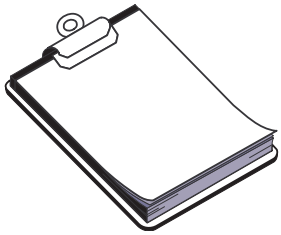	_____ worms	_____ worms
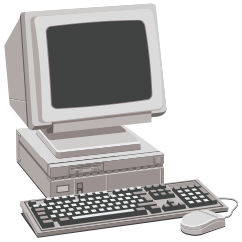	_____ worms	_____ worms
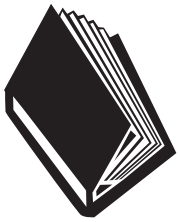	_____ worms	_____ worms