Name _____

Classify Shapes

Color or outline the shapes the correct color.

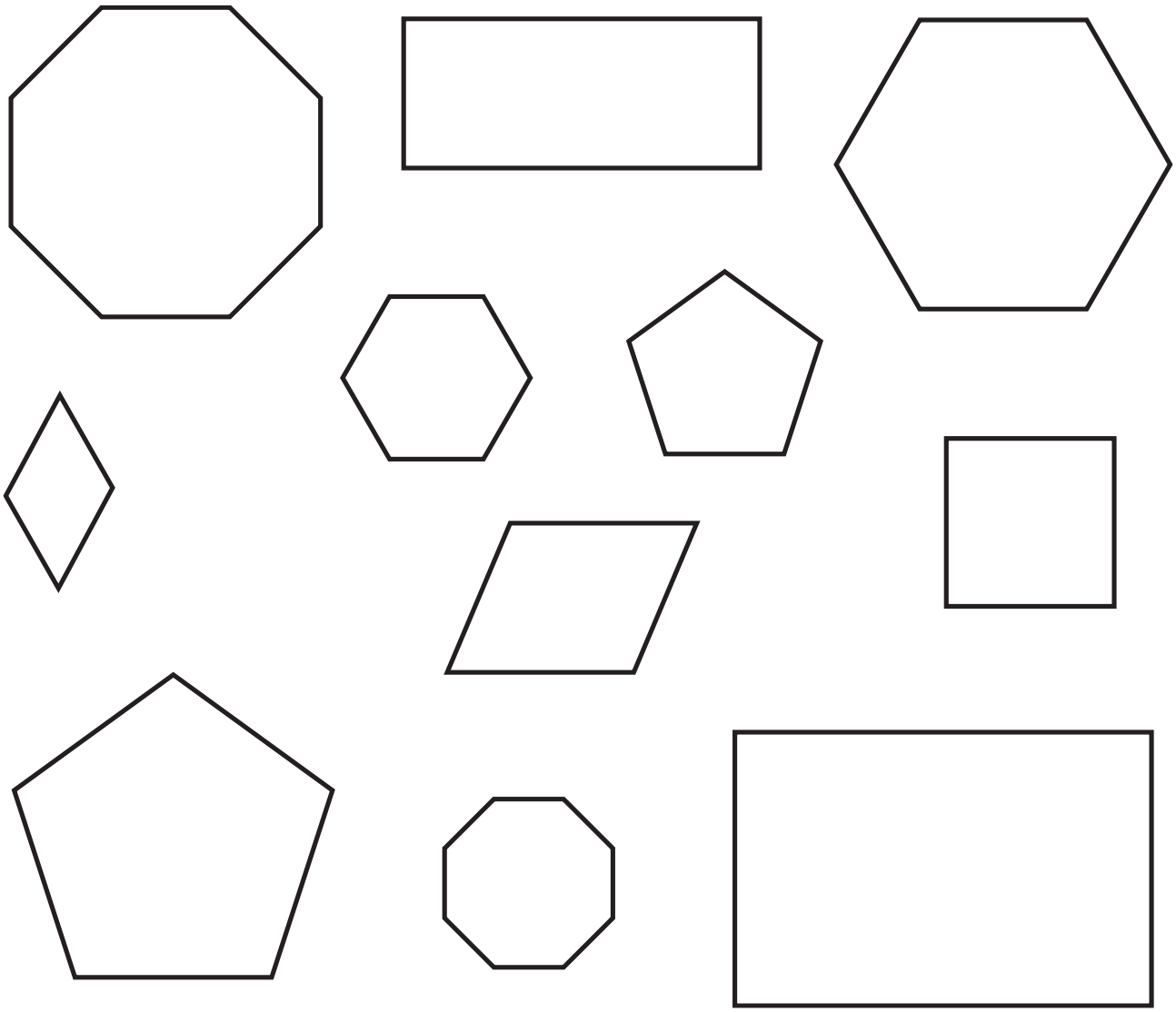

hexagon	octagon	pentagon	quadrilateral
yellow	green	red	blue

How many sides does each shape have?

quadrilateral _____ hexagon _____

octagon _____ pentagon _____