Prism Bases and Faces
Name_____

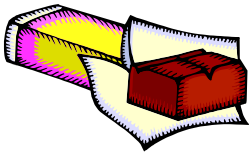

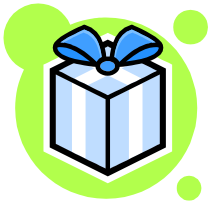

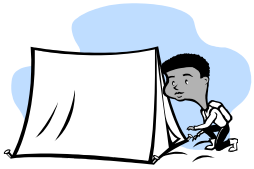

Use a Geo-Solid or a net to answer the questions below.

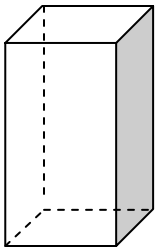

1. What is the shape of the base on this right rectangular prism?
2. How many bases are there?
3. What is the shape of the lateral faces on this prism?
4. How many lateral faces are there?

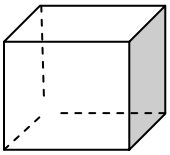

5. What is the shape of the base on this cube?
6. How many bases are there?
7. What is the shape of the lateral faces on this prism?
8. How many lateral faces are there?

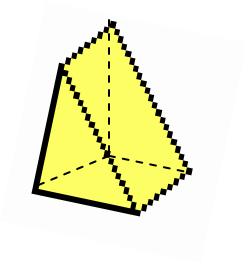

9. What is the shape of the base on this triangular prism?
10. How many bases are there?
11. What is the shape of the lateral faces on this prism?
12. How many lateral faces are there?

13. All prisms have _____ (number) bases.

14. The lateral faces of all prisms are _____ (shape).

15. Explain how the bases of the right rectangular prism compare to the bases of a triangular prism.

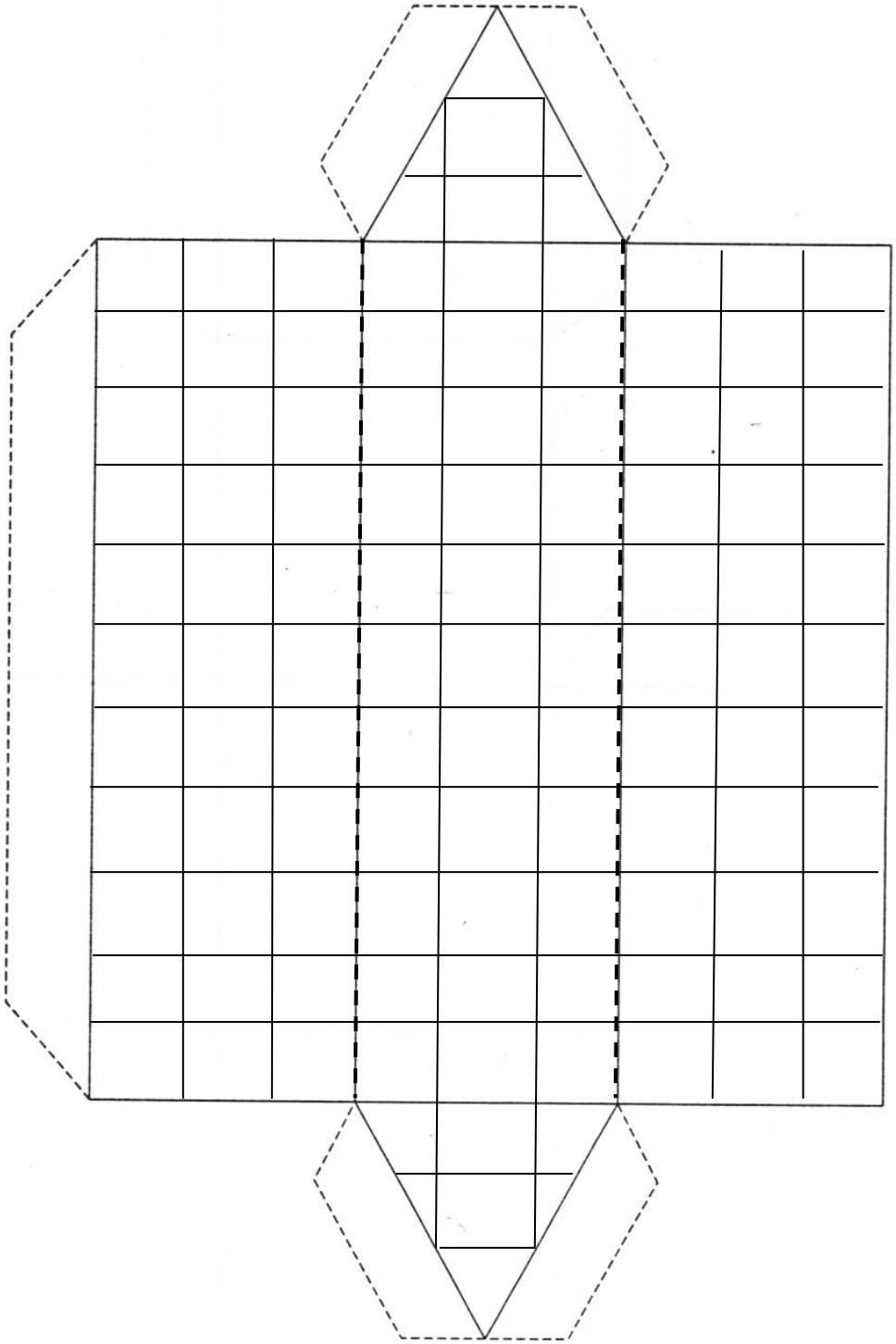

Triangular Prism

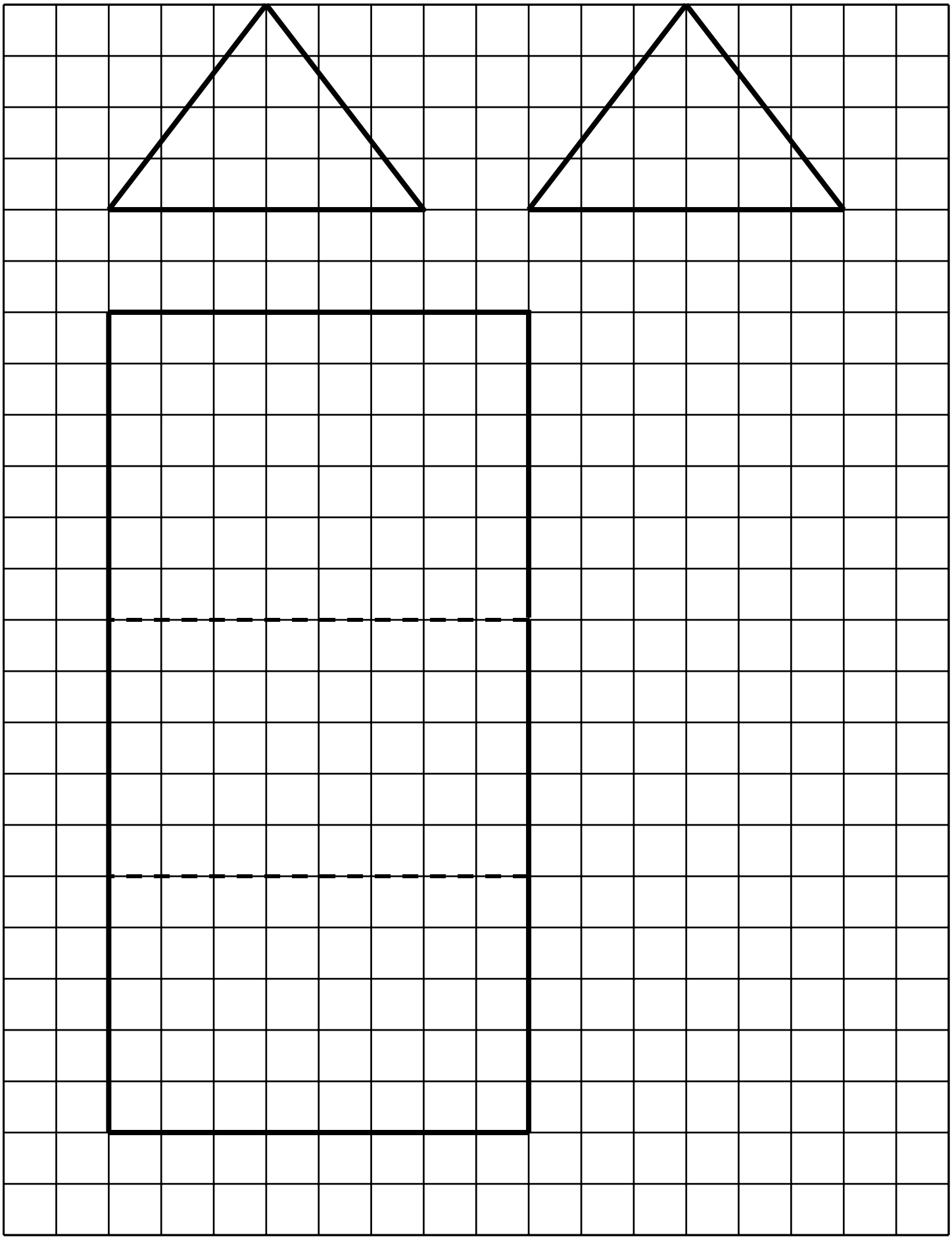