Representing Equations **Name** _____

Balance, Cups and Counters	Algebra	x =	Check
1. 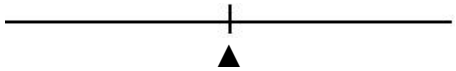			
2. 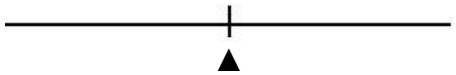			
3. 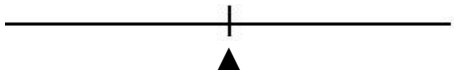			
4. 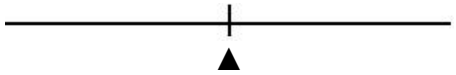			
5. 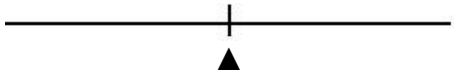			
6. 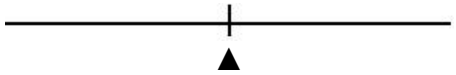			
7. 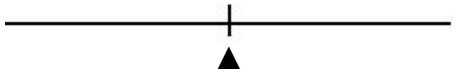			

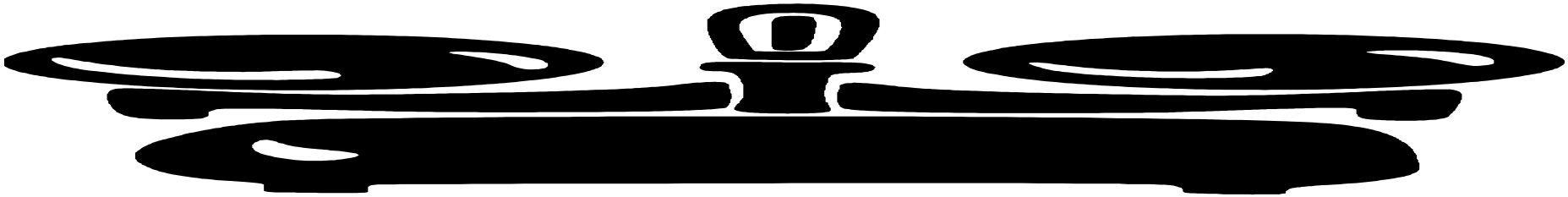

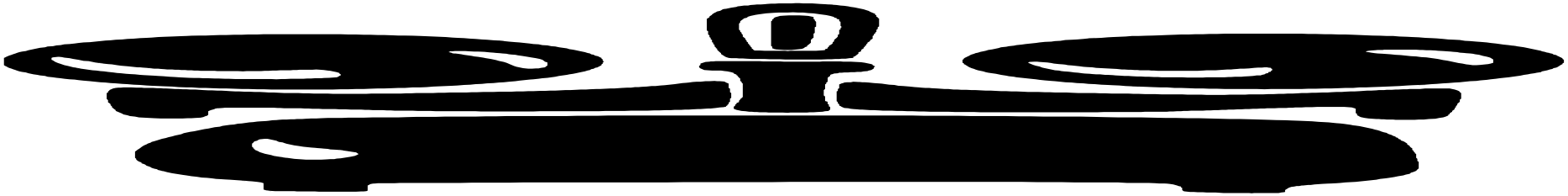

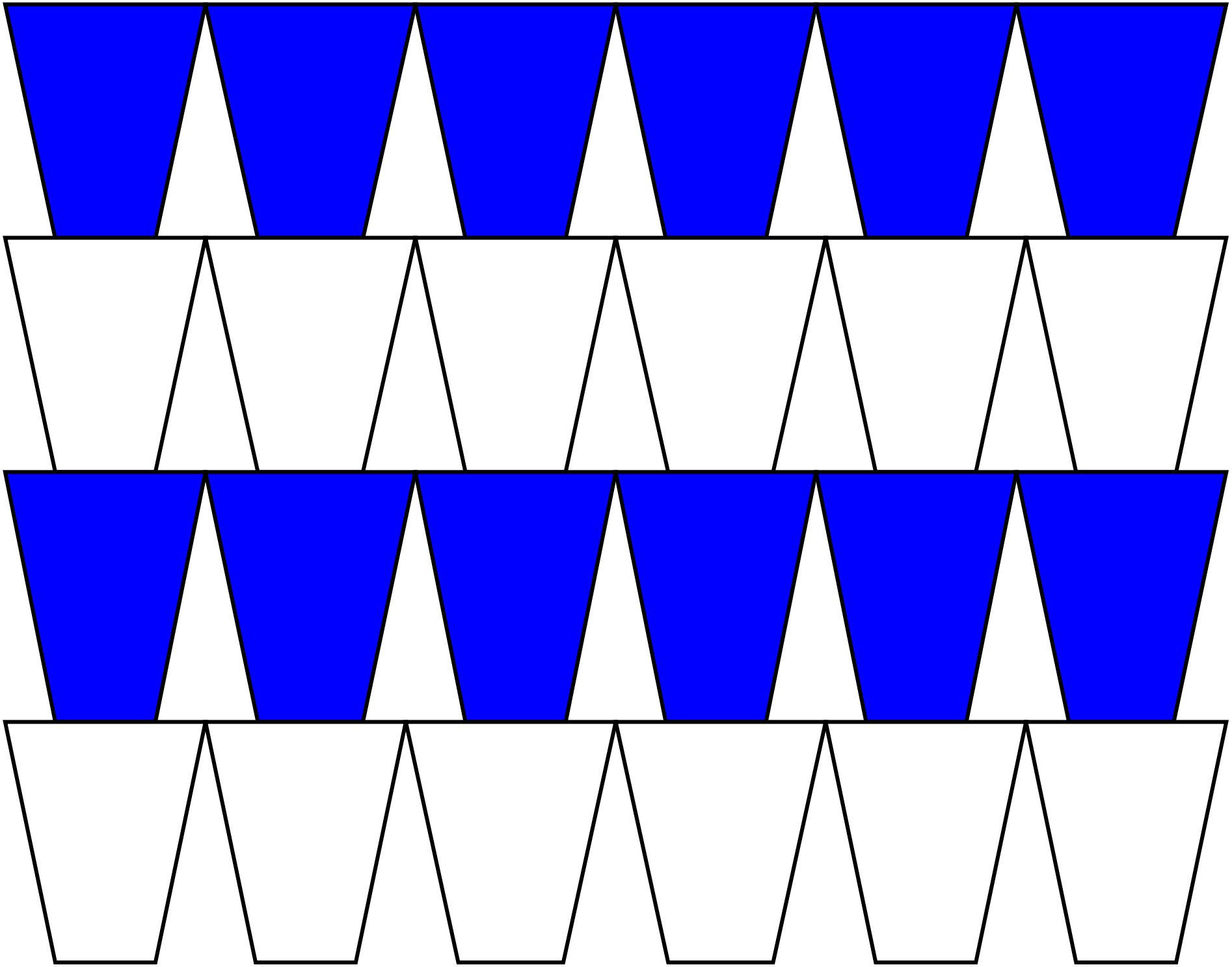

8.			
9.			
10.			
11.			
12.			
13.			
14.			