Area of Similar Figures **Name _____**

Each set of three figures below are similar within the set.

1.

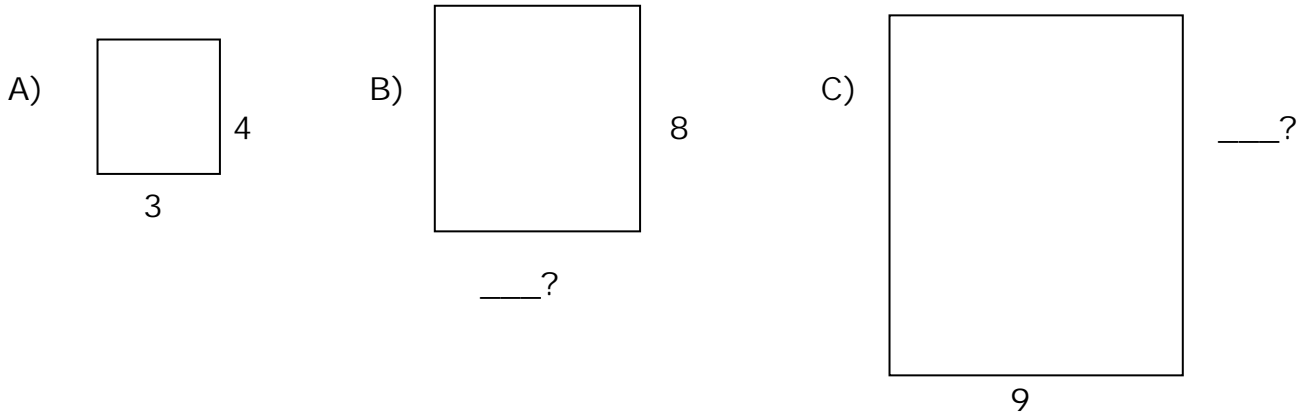

Fill in the blanks for the missing measurements for figures B and C. What is the scale factor for B _____? For C_____?

2. Find the area for A, and then find the area for B and for C using the scale factors.

A) B) C)

3.

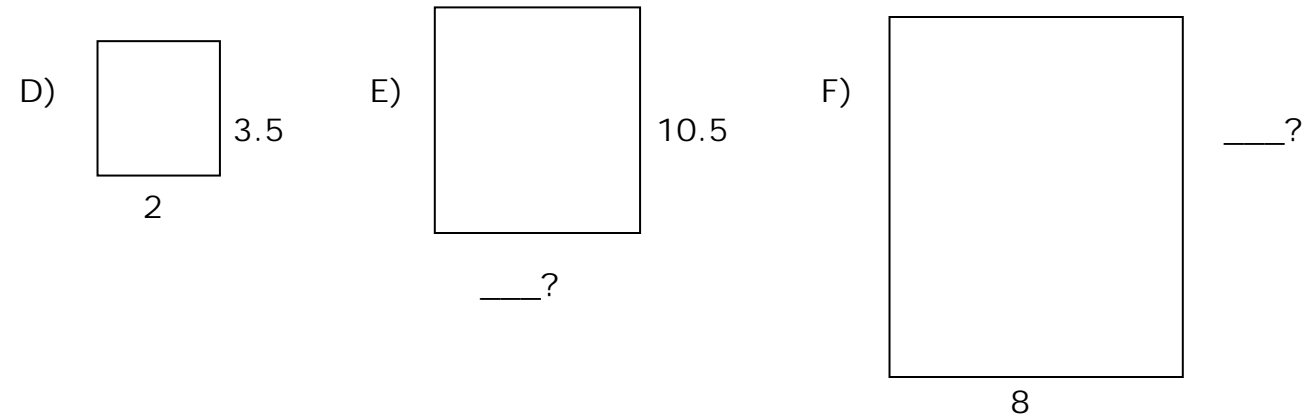

Fill in the blanks for the missing measurements in figures E and F. What is the scale factor for E _____? For F_____?

4. Find the area for D, and then find the area for E and for F using the scale factors.

D) E) F)

5. Fill in the blanks for the missing measurements for figures H and I. What is the scale factor for H _____? For I_____?

G)

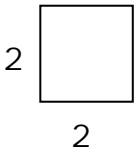

H)

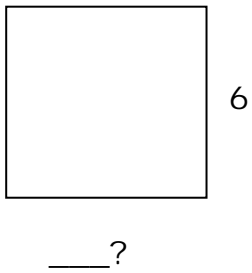

I)

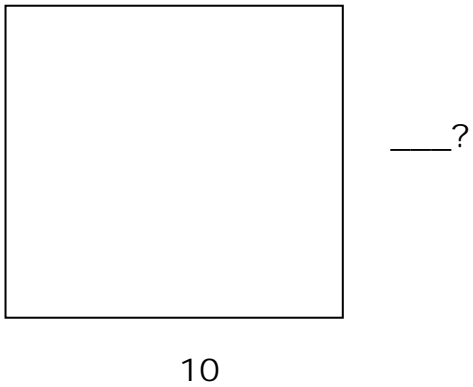

6. Find the area for G, and then find the area for H and for I using the scale factors.

G) H) I)

7. What is the scale factor for circle K _____? For circle L_____?

J)

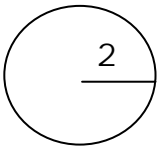

K)

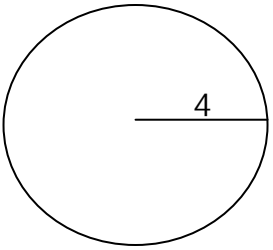

L)

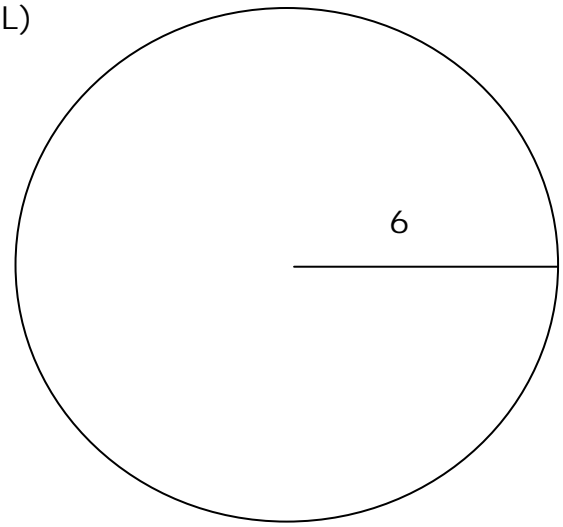

6. Find the area for J, and then find the area for K and for L using the scale factors.

J) K) L)