WINDOWS, DOORS, ROOFS, AND HOUSING STYLES WORKSHEET

Name: _____ Period: _____

1. What are five reasons we have windows?
    a.
    b.
    c.
    d.
    e.

2. What are the basic types of windows used in housing construction?
    a.
    b.
    c.

3. According to standard building codes, what percentage of floor area in a room is required for light?

4.

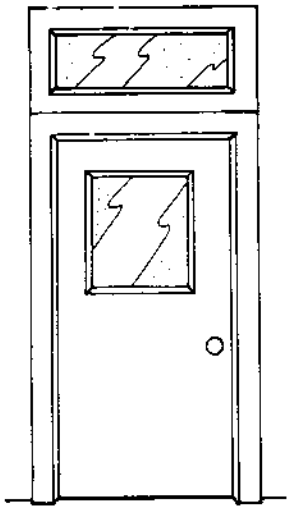

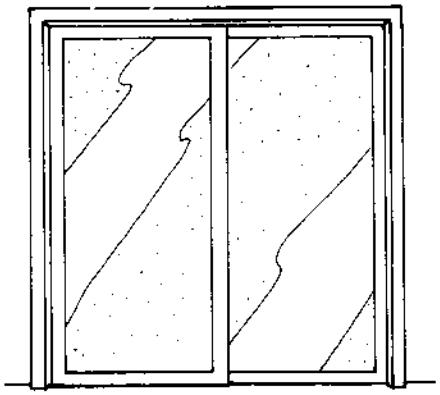

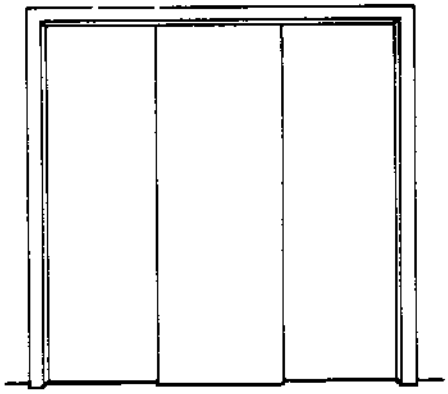

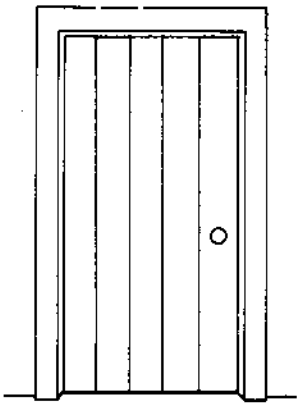

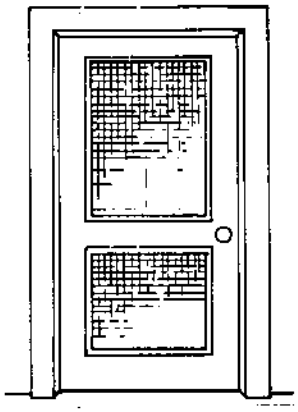

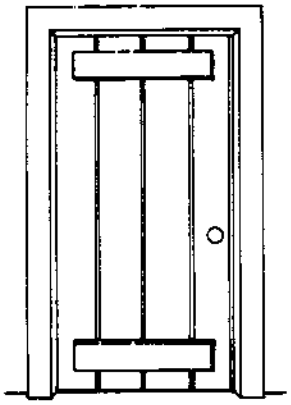

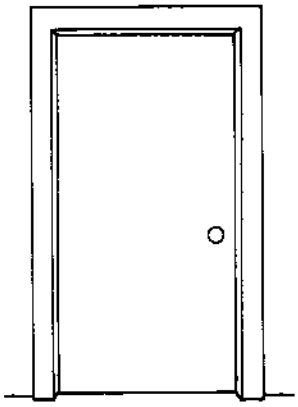

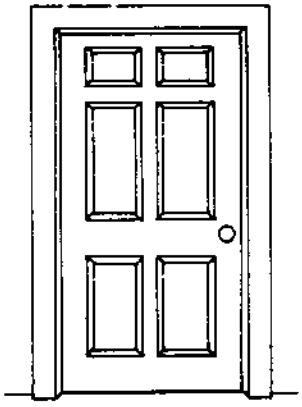

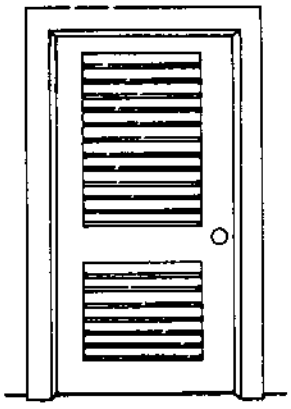

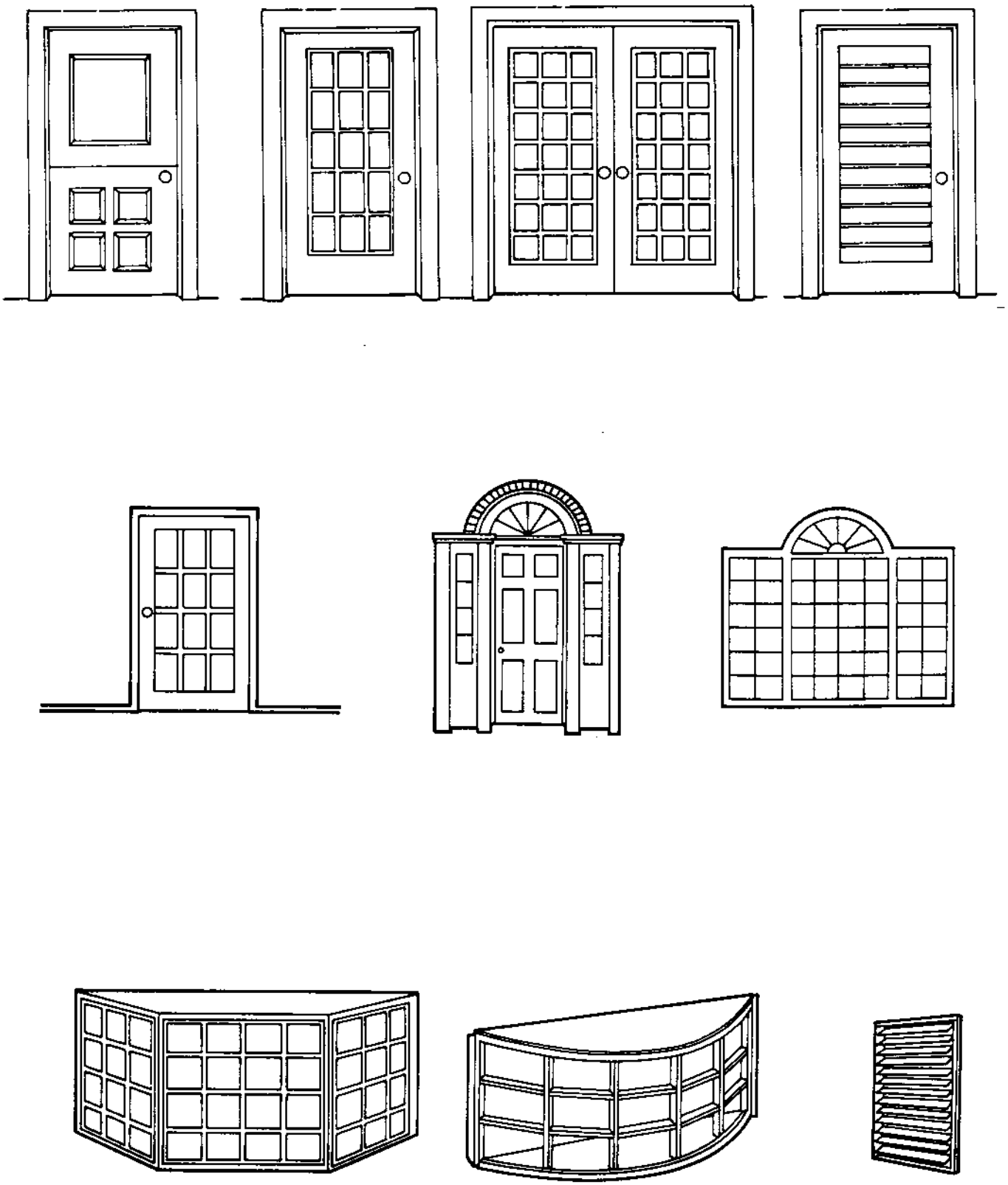

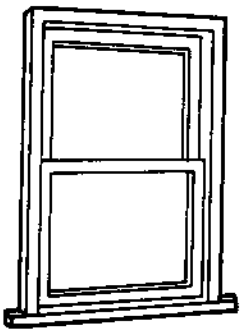

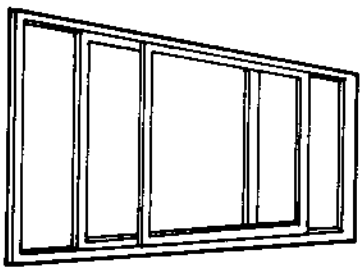

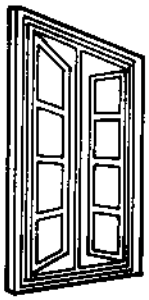

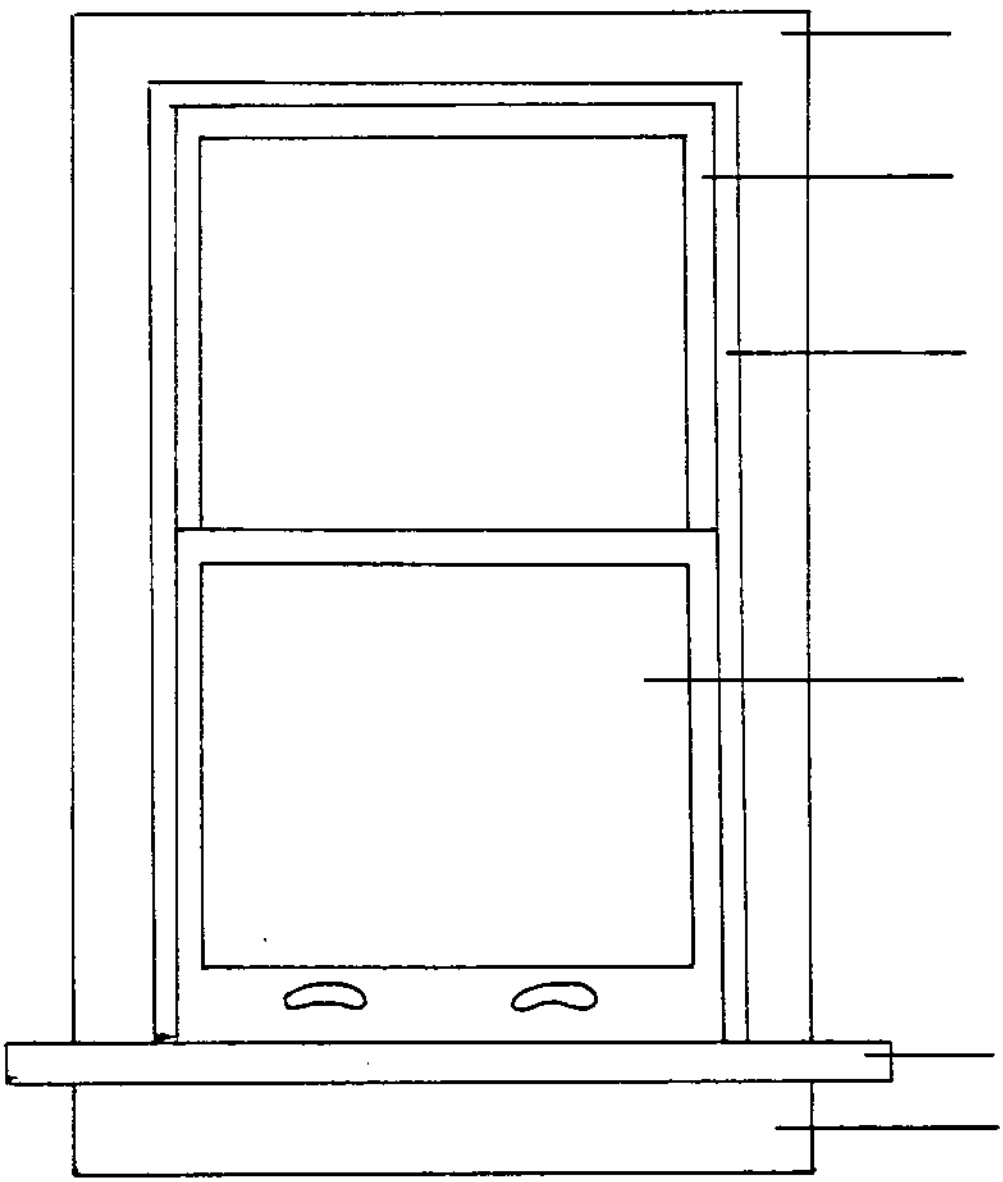

According to standard building codes, what percentage of the floor area in a room is required for ventilation?

Roof Styles

A specific architectural style is characterized by a collection of design details. These details include the size and shape of windows, the size and placement of a porch, and the presence or absence of columns. One of the design details that is usually considered a major characteristic of a housing style is the roof. The illustrations below show several distinct roof styles. Try to identify each one before checking the key below for correct answers.

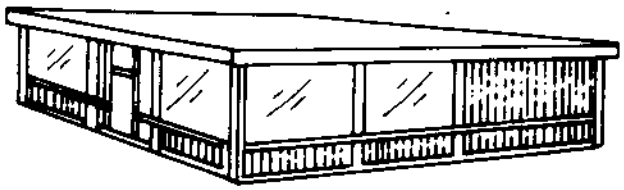

A

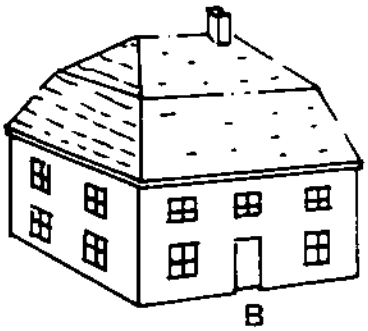

B

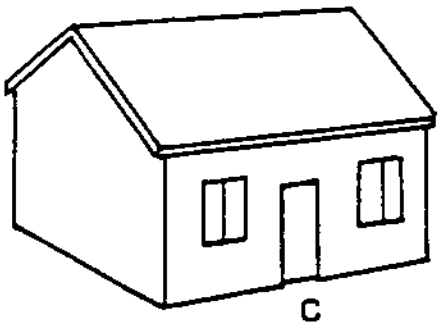

C

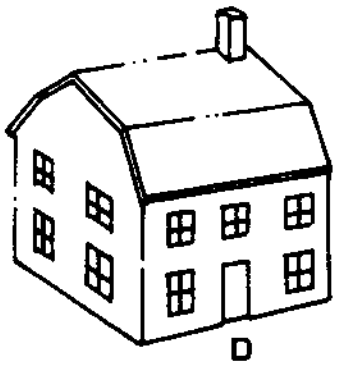

D

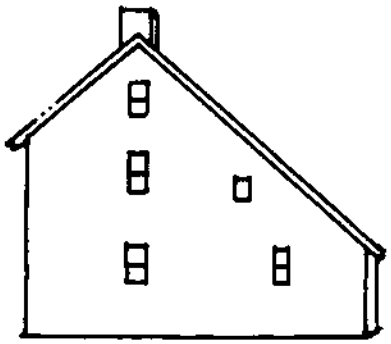

E

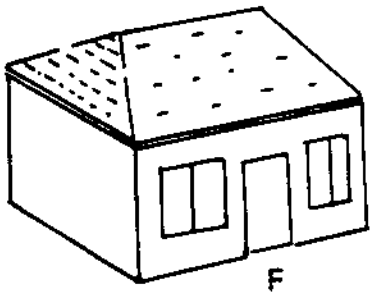

F

Thinking It Over

1. Which of these roof styles are represented in your community?
2. The Saltbox roof is shown in profile. On which side, right or left, does the front entrance appear on this style home?

Key: a. Flat b. Mansard c. Gabled (Pitched) d. Gambrel e. Saltbox f. Hip

Copyright © Glencoe/McGraw-Hill

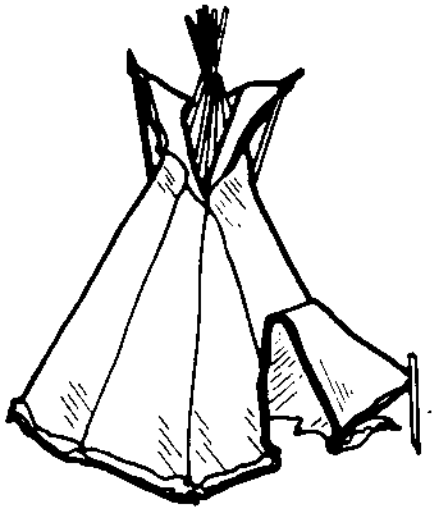

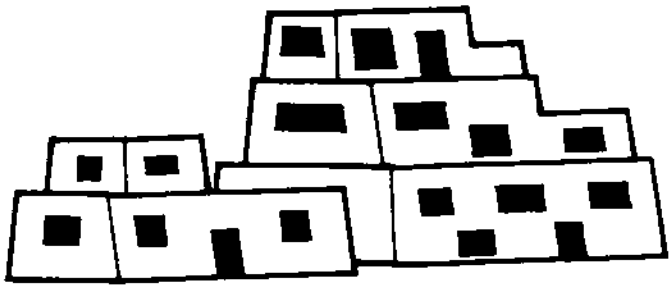

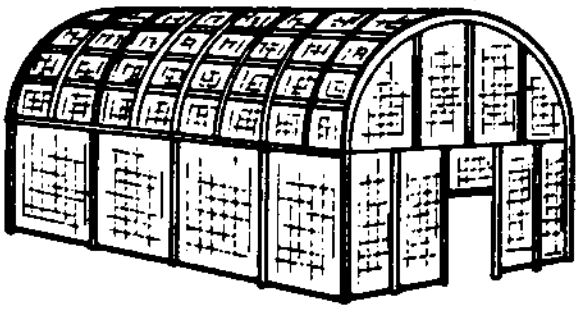

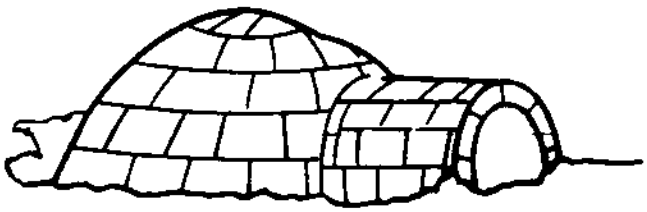

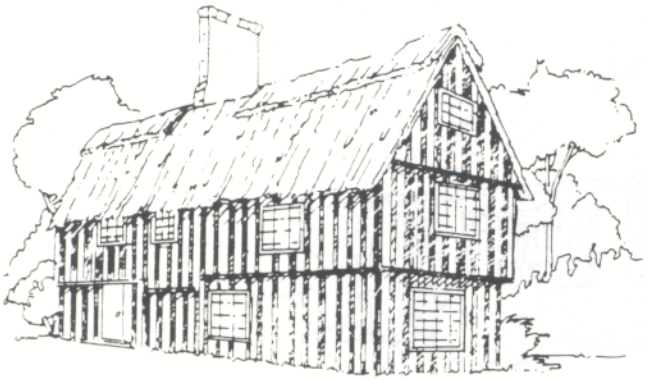

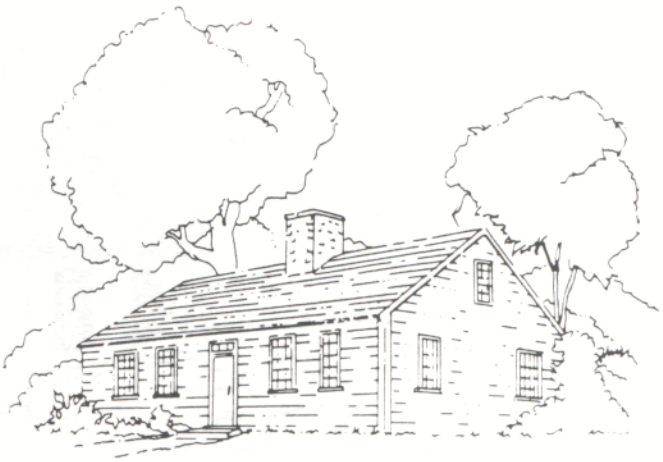

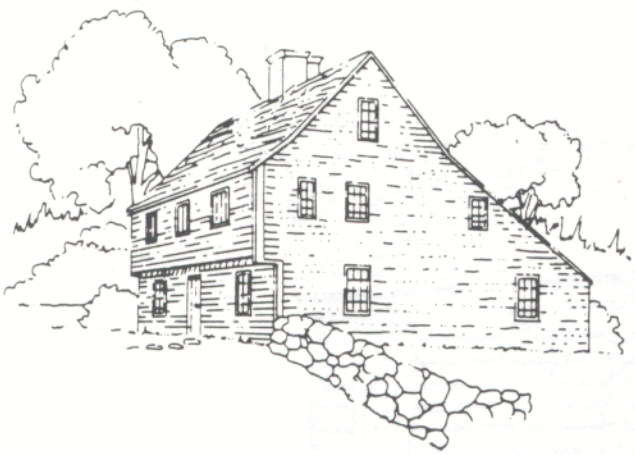

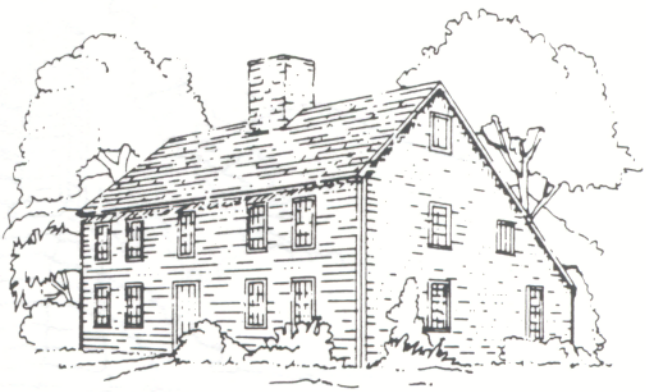

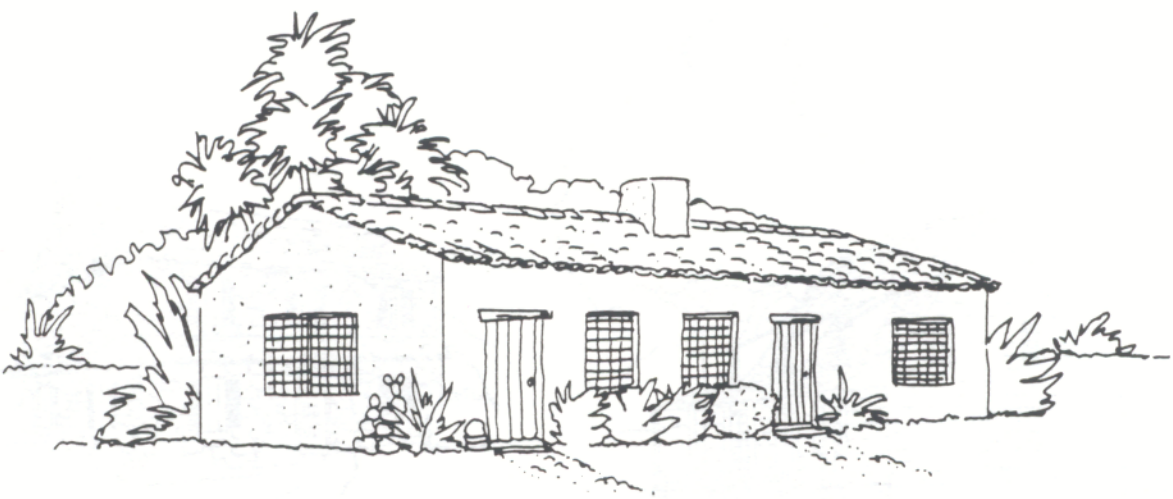

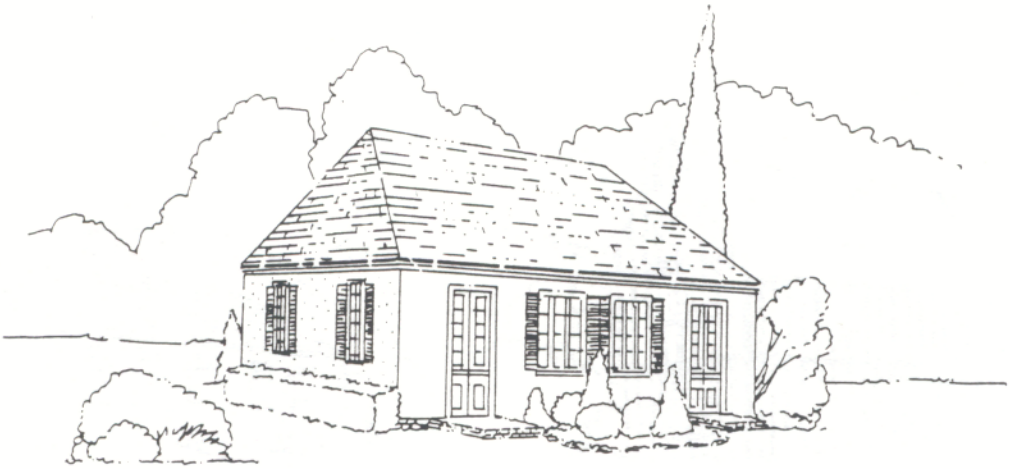

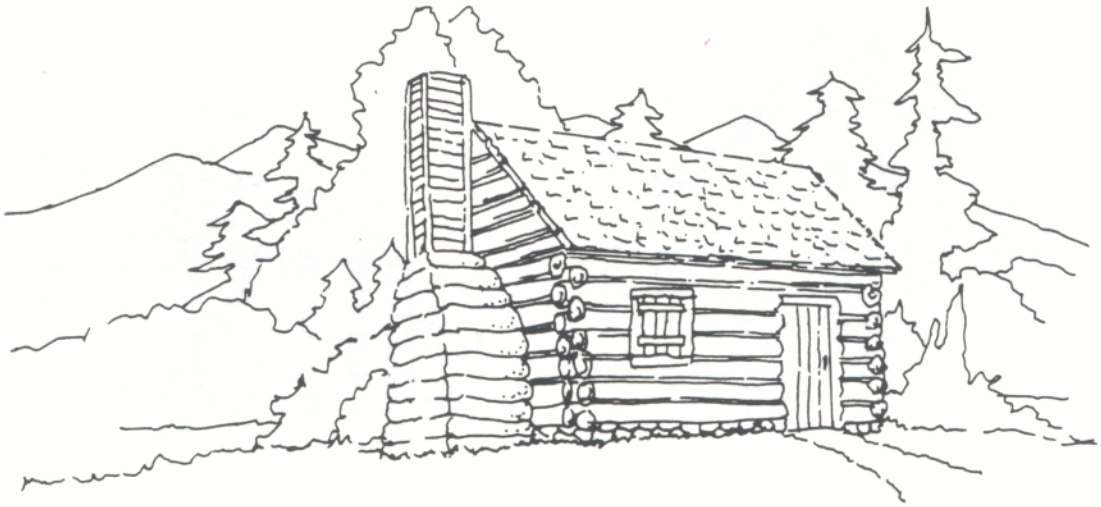

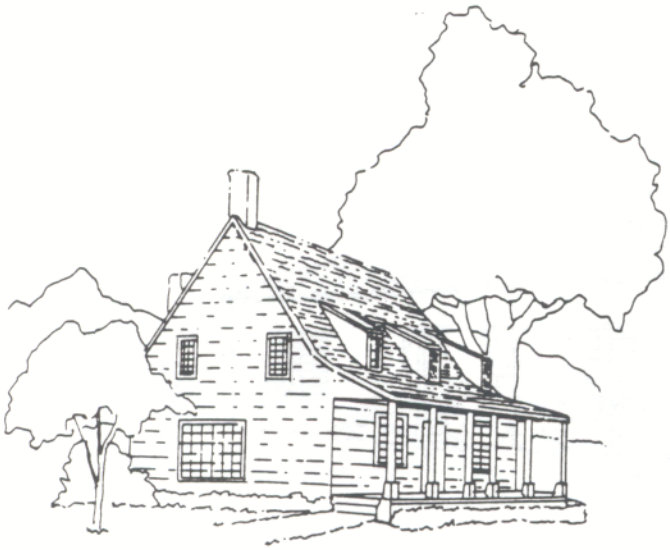

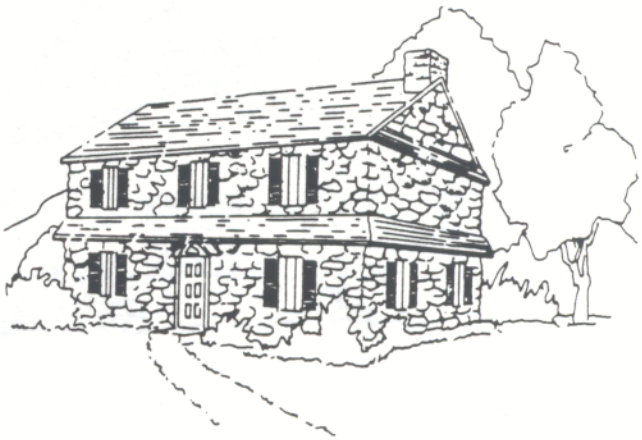

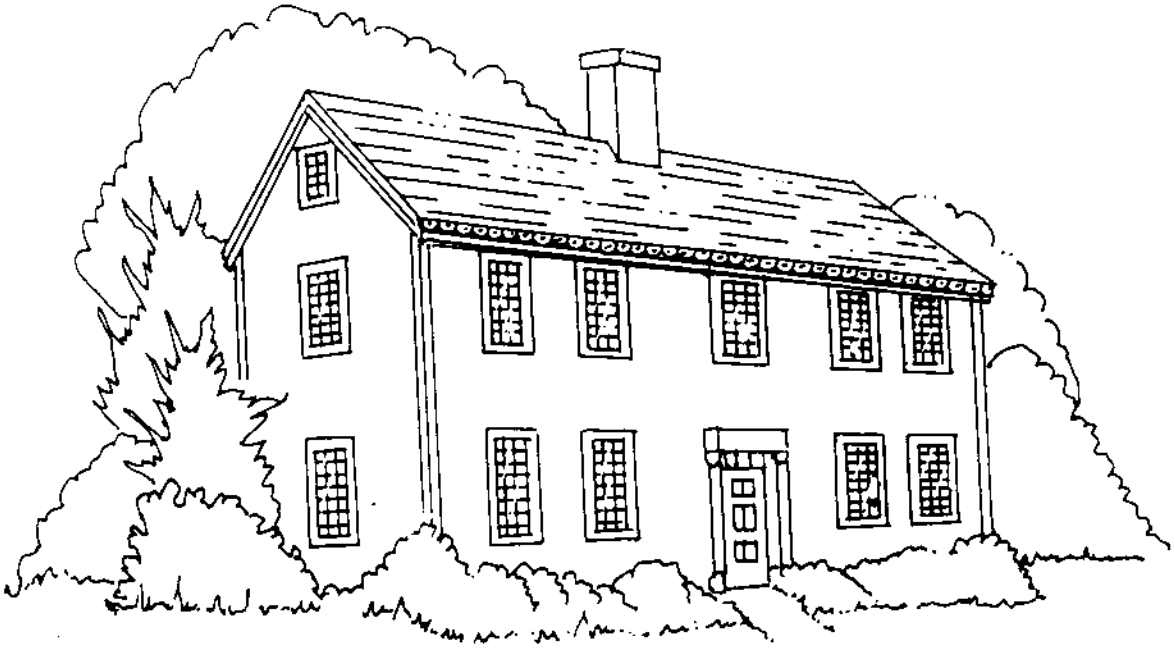

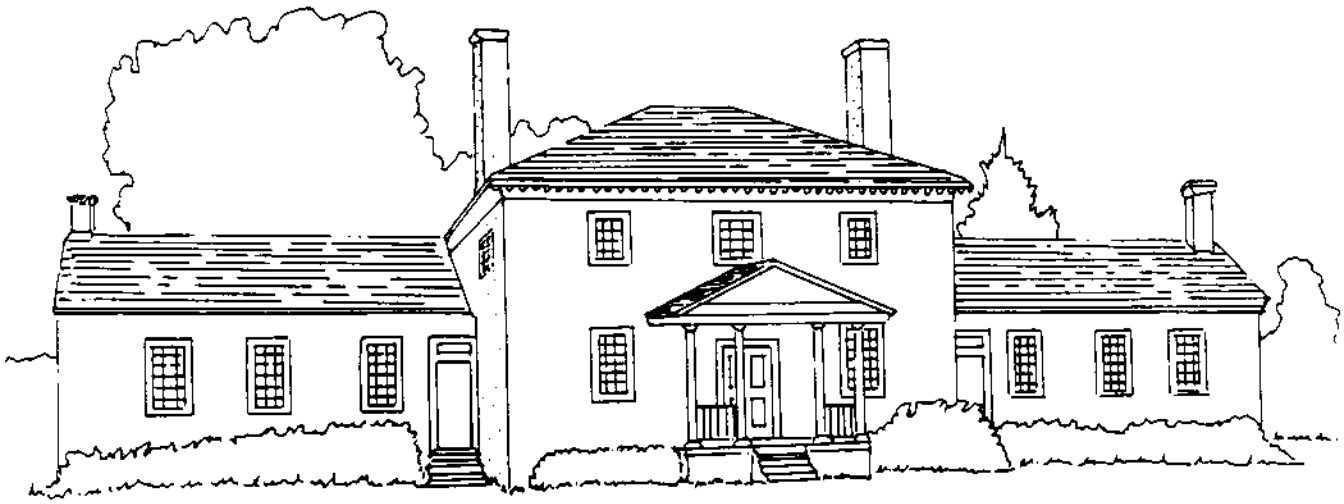

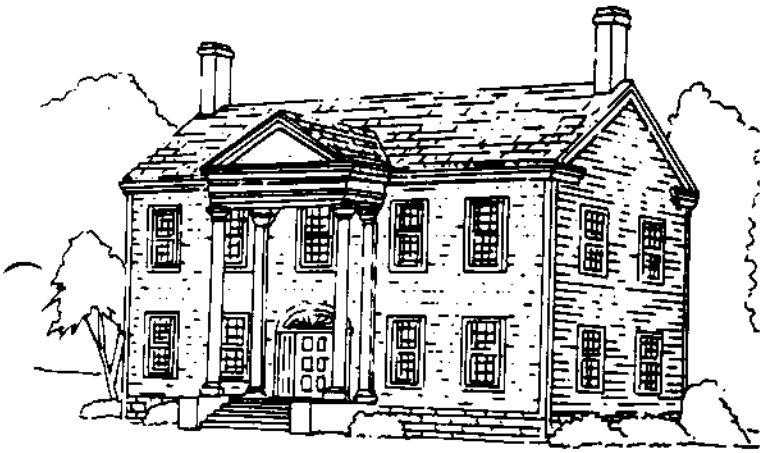

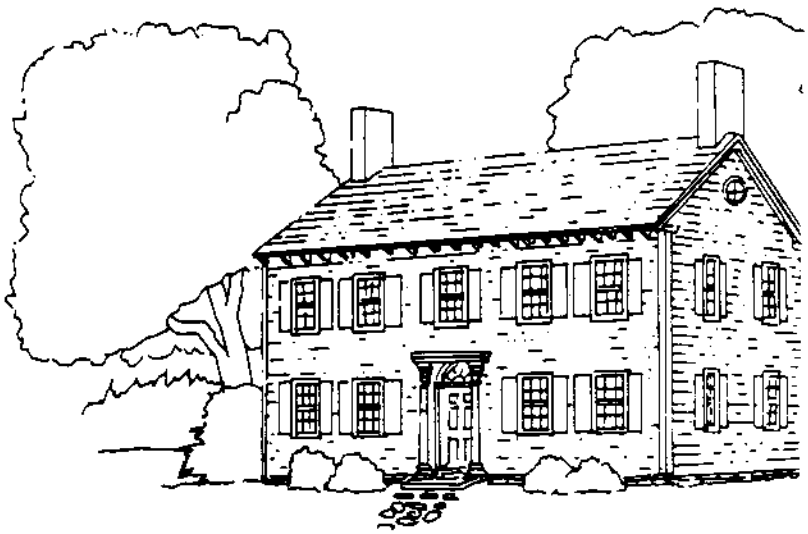

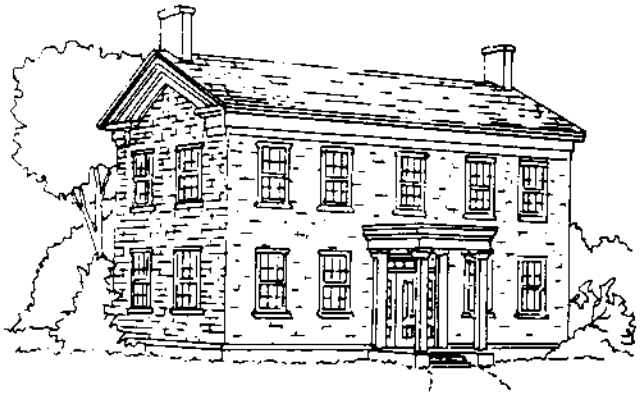

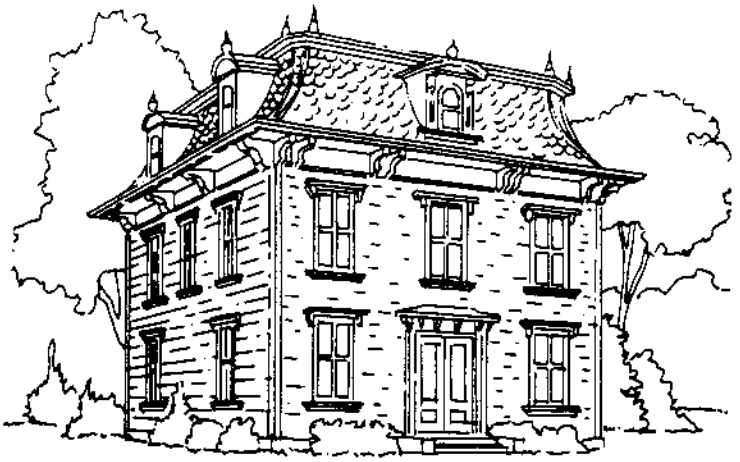

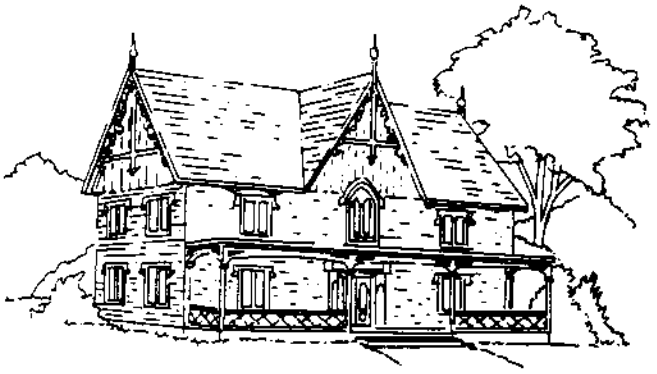

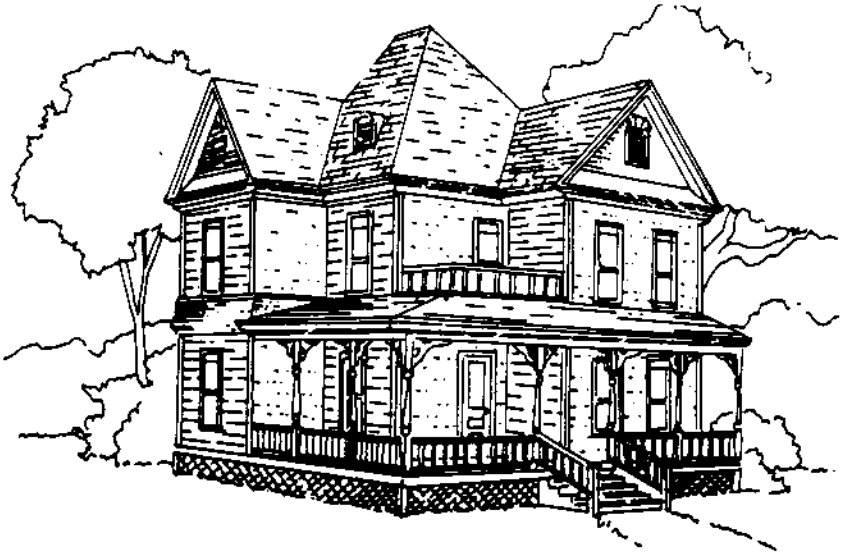

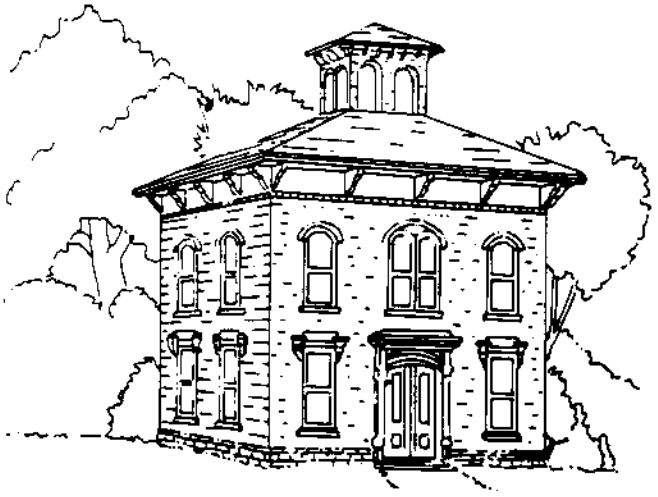

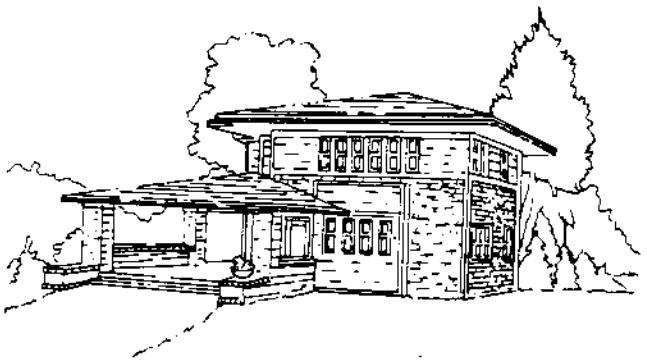

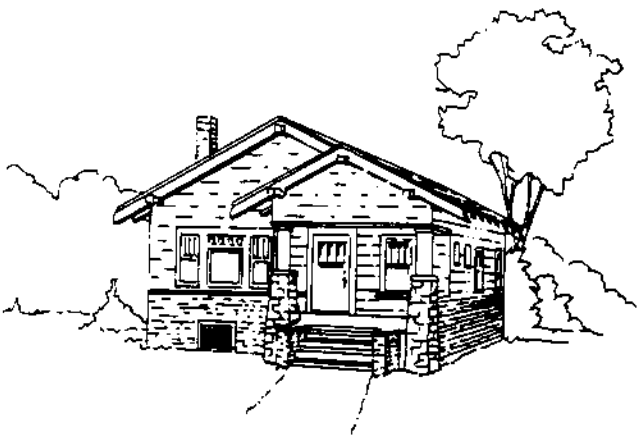

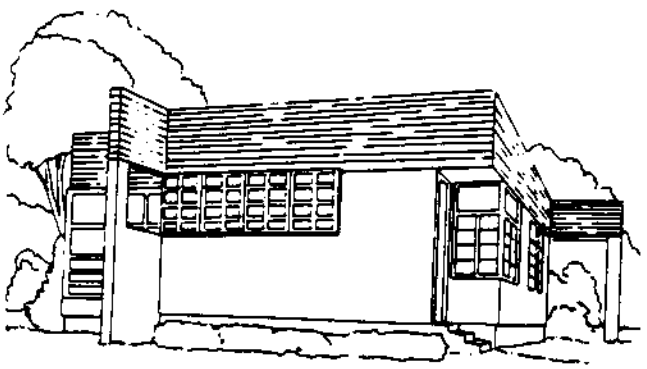

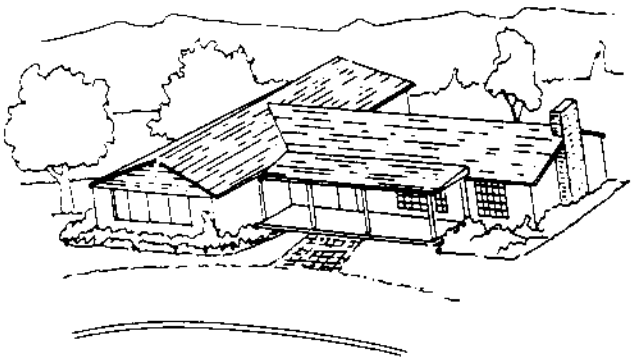

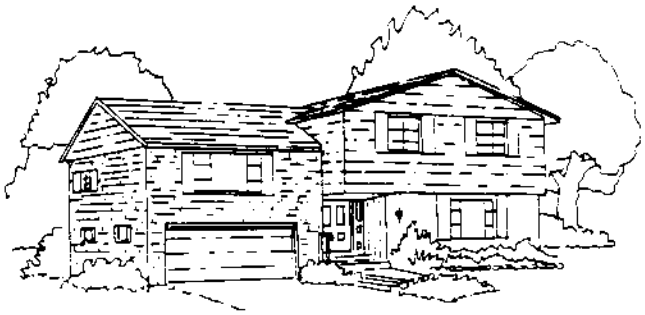

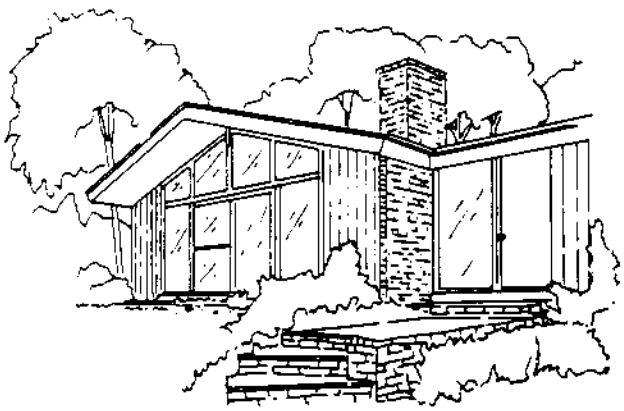

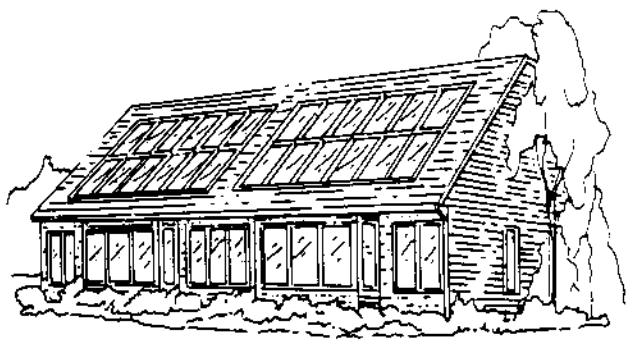

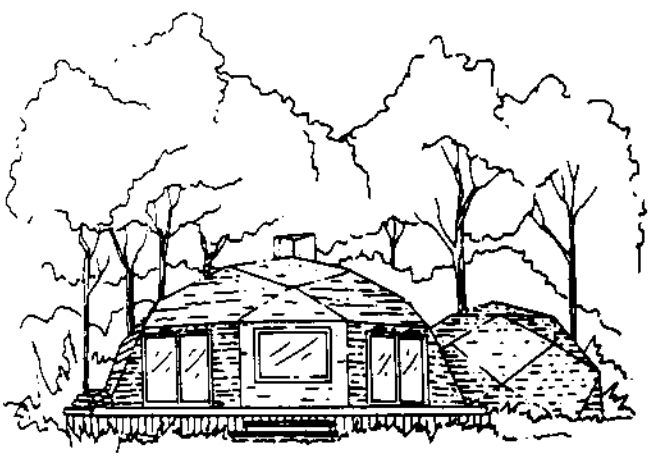

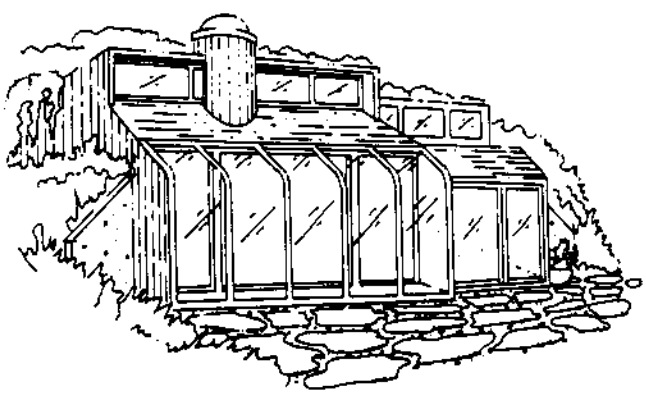